Convert pounds and pence

1

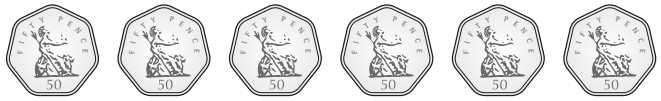

a) Circle £1

b)

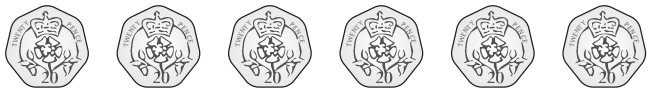

Circle £1

c)

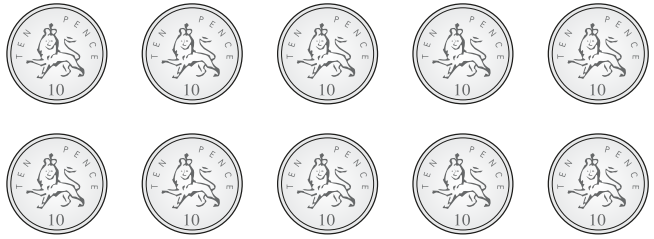

Circle £1

d)

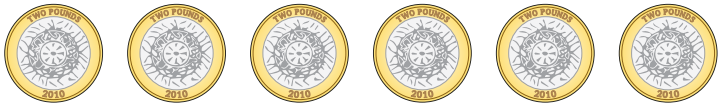

Circle £10

2 How many 1p coins do you need to make £1?

3 Write the price of each item in pence.

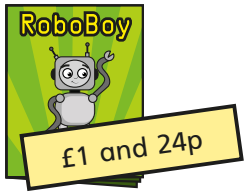

£1 and 24p

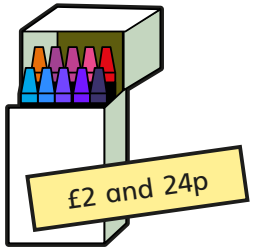

£2 and 24p

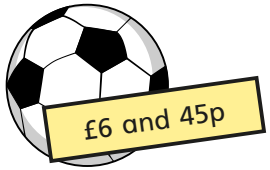

£6 and 45p

4 Write each amount in pounds and pence.

a) 274p
374p
474p

b) 592p
591p
590p

c) 111p

d) 405p

5

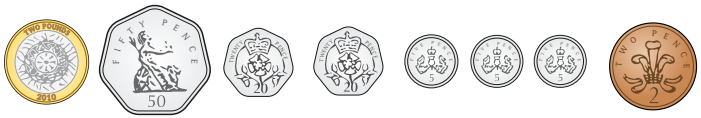

Annie has some coins.

a) How much money does Annie have?

b) What is 10p more?

What is 10p less?

c) What is 100p more?

What is 100p less?

6

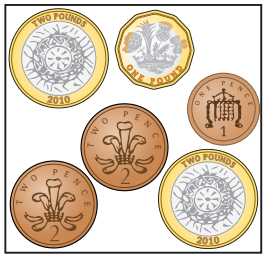

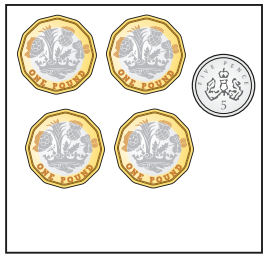

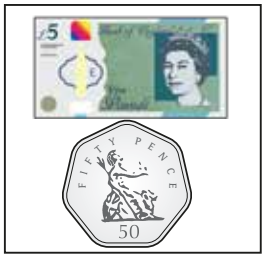

What amount is represented in each box?

© White Rose Maths 2019

4 Write each amount in pounds and pence.

a) 274p
374p
474p

b) 592p
591p
590p

c) 111p

d) 405p

5

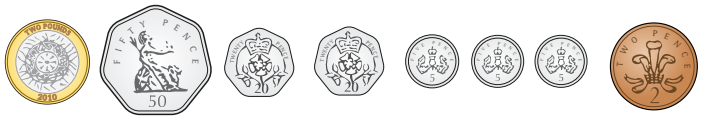

Annie has some coins.

a) How much money does Annie have?

b) What is 10p more?

What is 10p less?

c) What is 100p more?

What is 100p less?

6

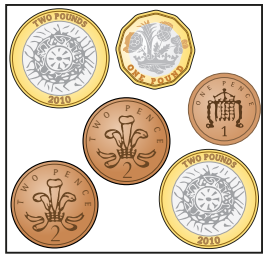

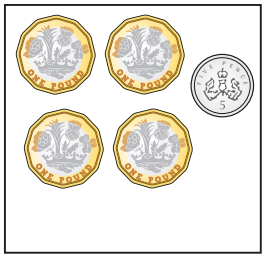

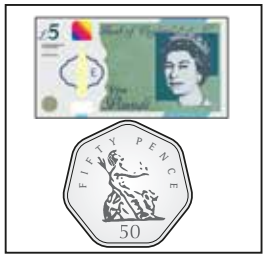

What amount is represented in each box?

7

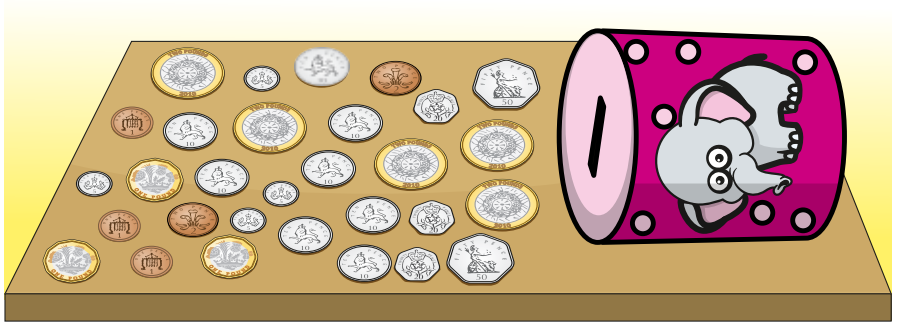

Eva empties out her money box.

How much money was in her money box?

How did you count the coins? Compare with a partner.

8 **a)** What is the fewest number of coins you can use to represent 315p?

b) Use 6 coins to make an amount that is more than £3, but less than £4.

Draw your answer.

Compare answers with a partner.

© White Rose Maths 2019